Name: _____

Degrees on a Thermometer

Directions: Record the correct temperature on each thermometer. Write the temperature with the correct unit.

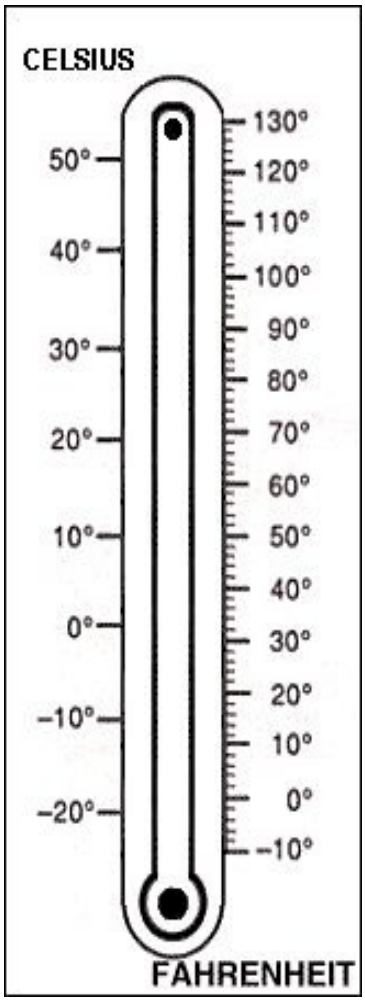

It was 56˚F and the temperature dropped 13˚.

_____

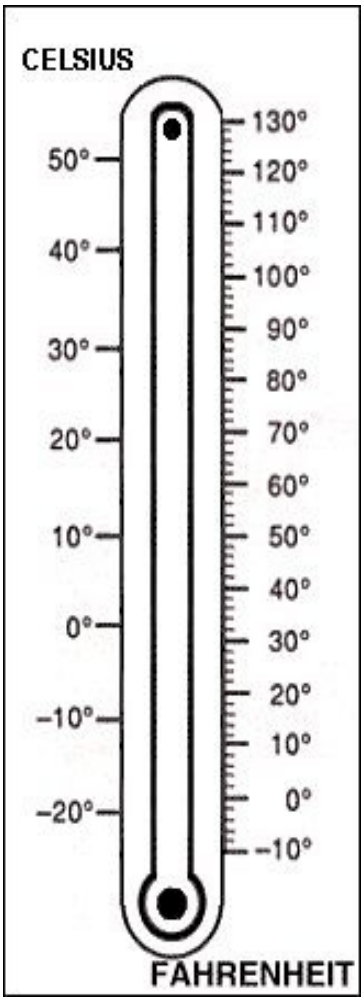

It was 0˚C and the temperature rose 52˚.

_____

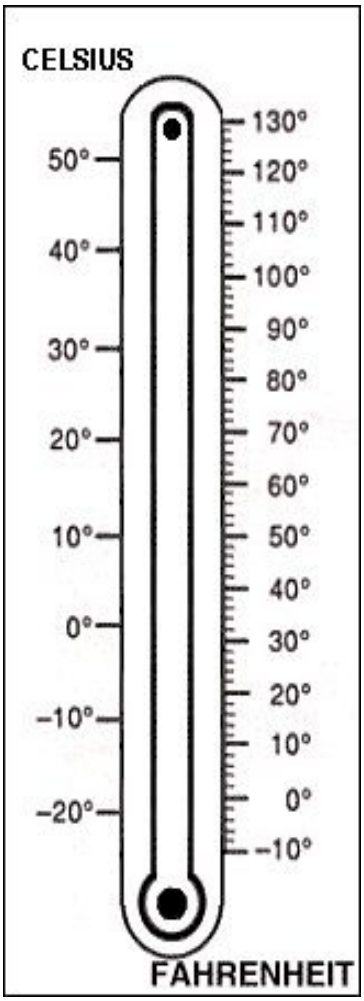

It was -10˚F and the temperature rose 55˚.

_____

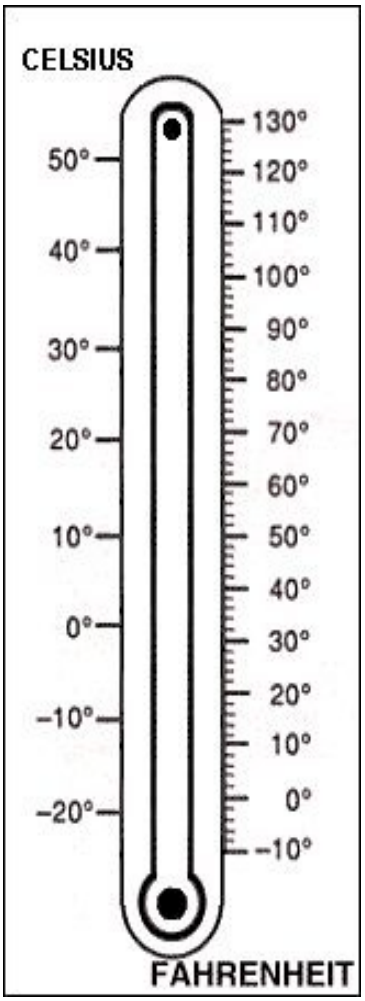

It was 46˚C and the temperature dropped 57˚.

_____

Write the corresponding Celsius temperature for each Fahrenheit temperature.

60˚F = _____ ˚C

10˚F = _____ ˚C

90˚F = _____ ˚C

55˚F = _____ ˚C

122˚F = _____ ˚C

32˚F = _____ ˚C

© www.HaveFunTeaching.com